Elm Class

Wednesday 13th May

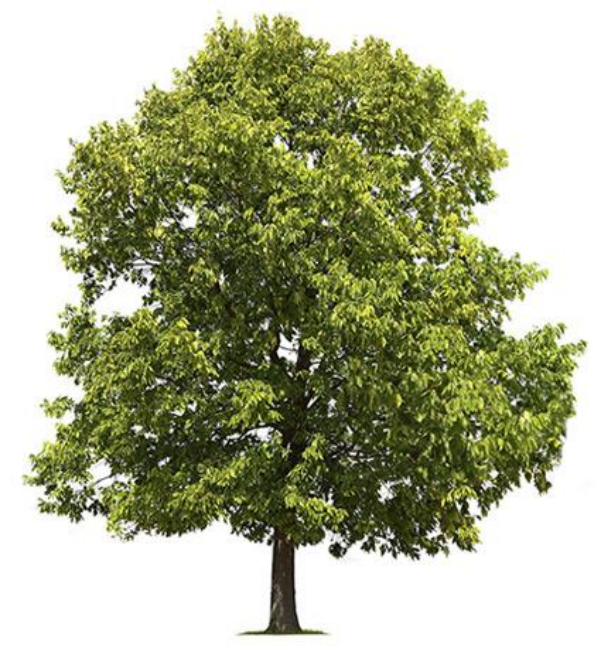

Miss Davies

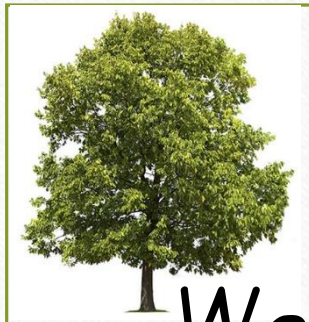

Wednesday 13th May

Hello Elm friends.
Happy Wednesday!

Today's lessons will be:

1. Phonics or Spellings
2. English
3. Maths
4. Geography

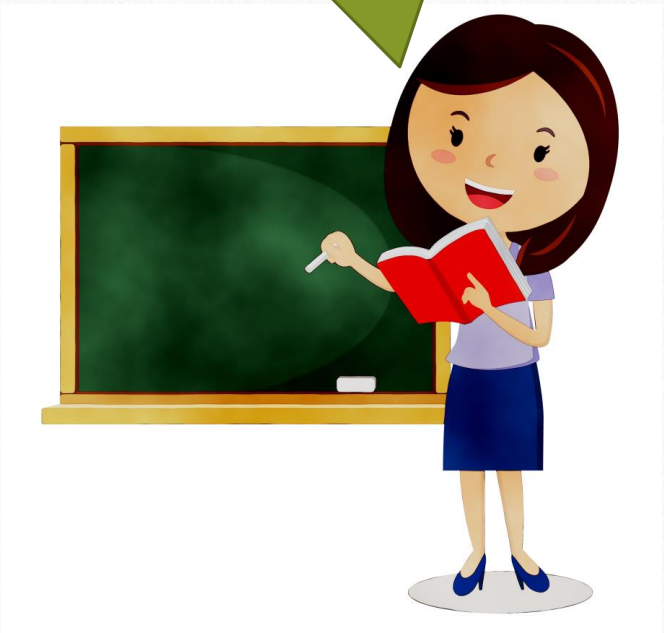

Year 1 Phonics

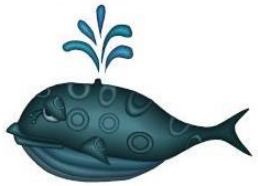

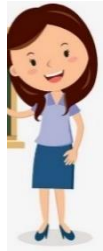

a-e

- Today's phonics is being taught by Josh from Letters and Sounds (on YouTube).
- It is important that you hear other people say the sounds so that you know how to pronounce them correctly.
- Adults – The clip is 30 minutes long (which is the usual length of our phonics lessons). If your child needs a break you can stop half way through then carry on.
- CLICK LINK: https://www.youtube.com/watch?v=q4jz3U25Xjk

Listen carefully and join in!

Year 2 LO: Spellings.

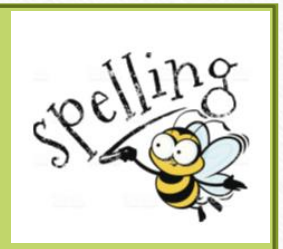

Use the grid to create a list of words that end in the suffix 'ment'.

Then pick 3 words and write a sentence to explain what each word means.

Example: Ointment is a type of cream that you can put on your skin.

enjoy employ docu oint state move	ment

Finished? Read a book for at least 10 minutes.

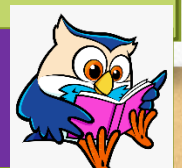

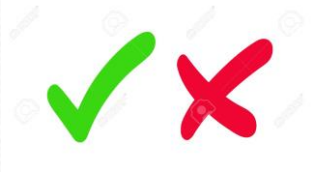

Year 1 English

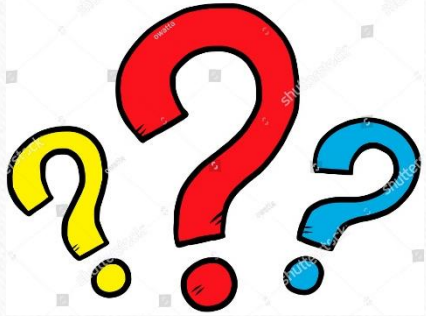

Answers from yesterday's work. Mark your own.

1.) Tom went to the shops.

2.) What is for dinner?

3.) How much does that cost?

4.) I like my new jumper.

5.) Is it going to rain today?

6.) What should we watch on TV?

7.) I like reading my new book.

8.) Do you like pizza?

9.) Can I have a snack?

10.) I like playing outside.

Did you find all the question sentences?

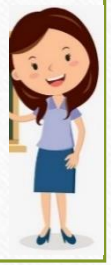

Year 2 English

Answers from yesterday's work. Mark your own.

Using coordinating conjunctions: and or but

1. John opened the box and looked inside.
2. Sue likes cheese but she doesn't like pizza.
3. I put on my gloves and went outside into the snow.
4. Joe can stay here or he can go home.
5. He loves playing football and / but hates playing rugby.
6. We can either buy an ice-cream or go on a ride.

Remember coordinating conjunctions join two sentences or clauses that are both of the same importance together.

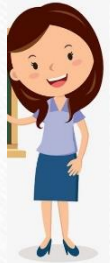

English

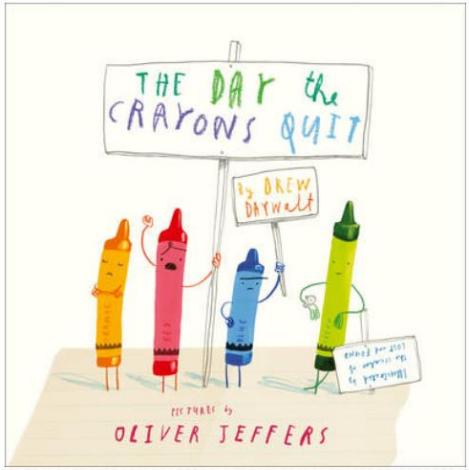

The day the crayons quit by Drew Daywalt. LINK: https://www.youtube.com/watch?v=Hrd-Wdxbg-Q

Wednesday 13th May

LO: Comprehension.

LISTEN TO: The Day the Crayons Quit by Drew Daywalt.
TASK: Choose one crayon and answer these questions in your book.

1. How had Duncan used this crayon before?
2. How did the crayon feel about being used?
3. What does the crayon want Duncan to do?
4. What would you do to make the crayon feel happy?

Year 2 (above as well as 5,6,7):

5. Why do you think all the crayons wanted to quit?
6. What would they do instead can you think of an example?
7. Write a few sentences explaining what the book is about.

Year 1 Maths

Answers from yesterday's work. Mark your own.

Maths vocabulary:

- O'clock
- minutes
- hour

1.)

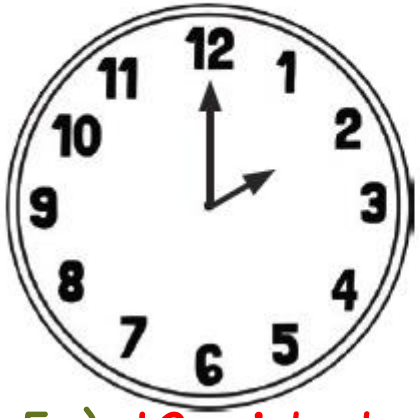

2 o'clock

2.)

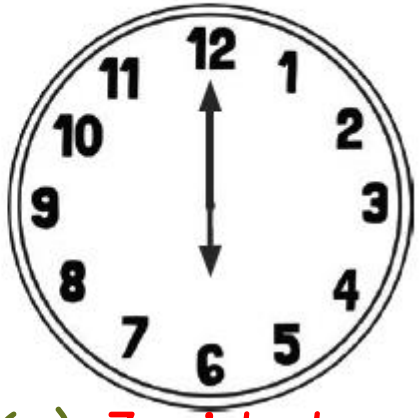

6 o'clock

3.)

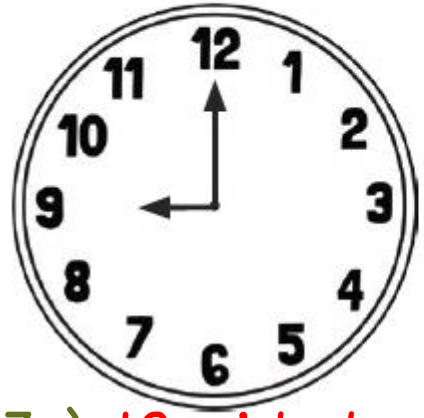

9 o'clock

4.)

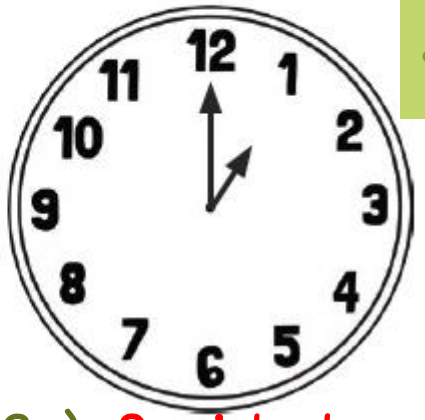

1 o'clock

5.)

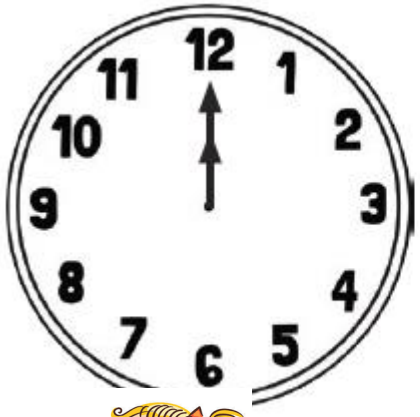

12 o'clock

6.)

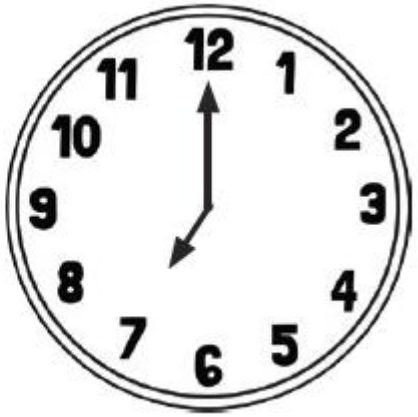

7 o'clock

7.)

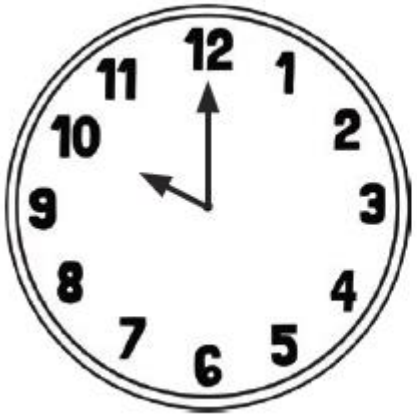

10 o'clock

8.)

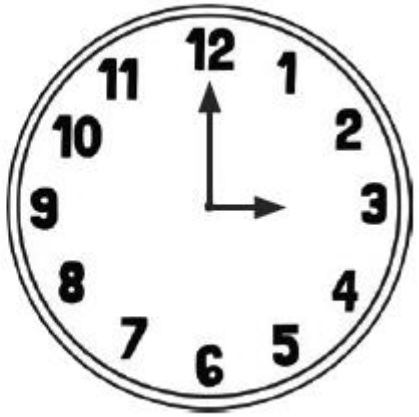

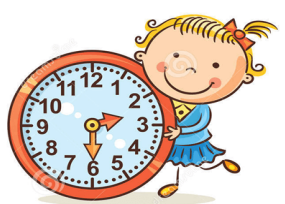

3 o'clock

Challenge – ask an adult to test you on reading o'clock on a clock at home. Could you have a go at reading clocks that have half past as well?

Year 1 Maths

Answers from yesterday's work. Mark your own.

9.)

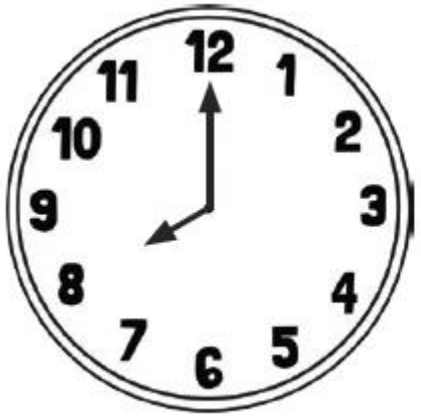

8 o'clock

10.)

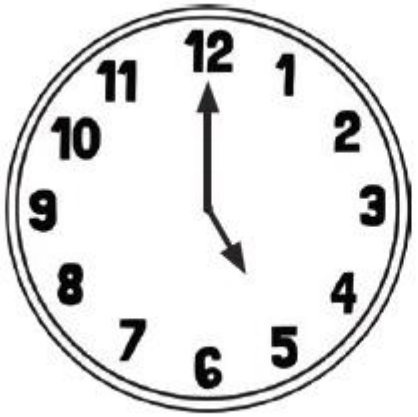

5 o'clock

11.)

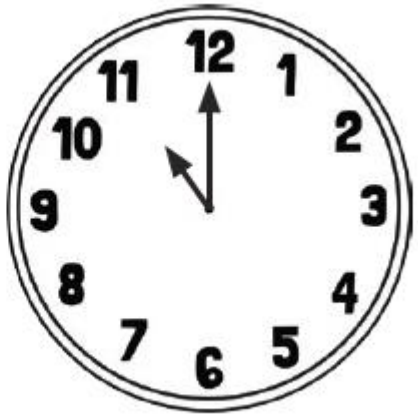

10 o'clock

12.)

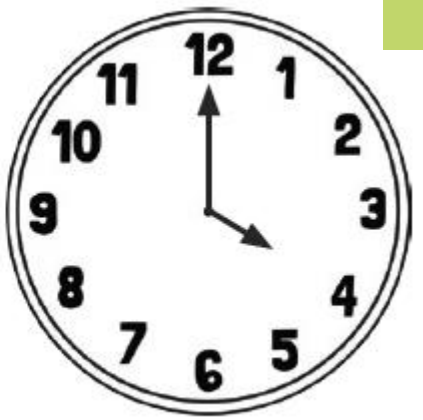

4 o'clock

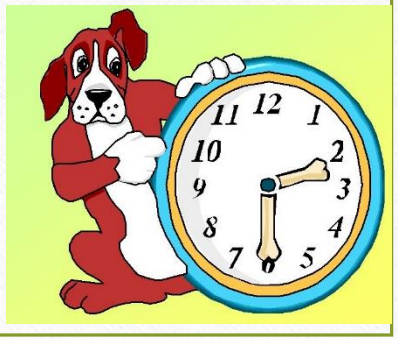

Maths vocabulary:

- O'clock
- minutes
- hour

Answers on tomorrow's slides.

Year 1 Maths

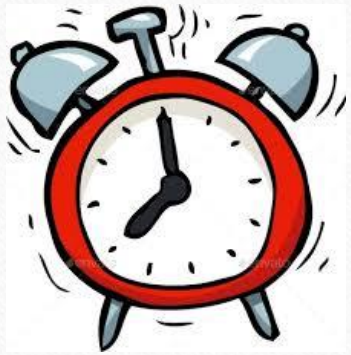

13.5.20

LO: Time.

- TASK 1: Fill in the missing words. Write the answers in your book.

1. There are ___ minutes in 1 hour.
2. There are ___ hours in 1 day.
3. The longer hand is the _____ hand.
4. The shorter hand is the _____ hand.

- TASK 2: Have a go at reading half past on the clock.

Read the clocks on the next slide.

Answers on tomorrow's slides.

Year 1 Maths

Maths vocabulary:

- O'clock
- Half past
- minutes
- hour

1.

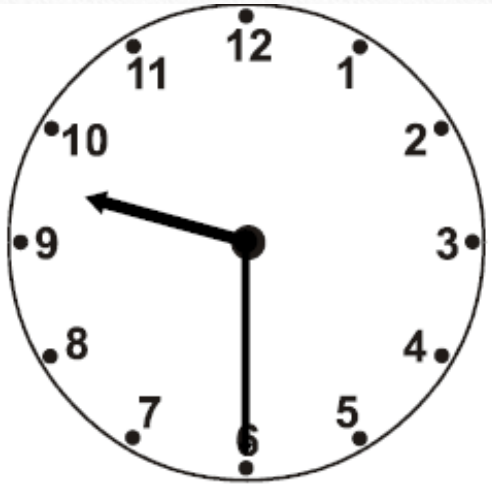

2.

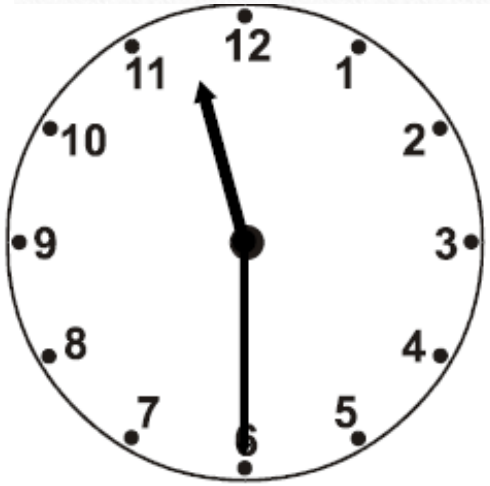

3.

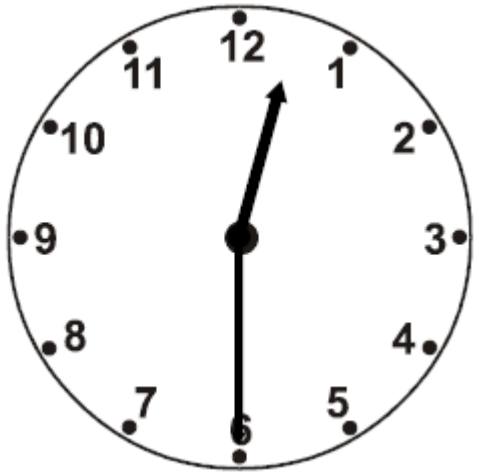

4.

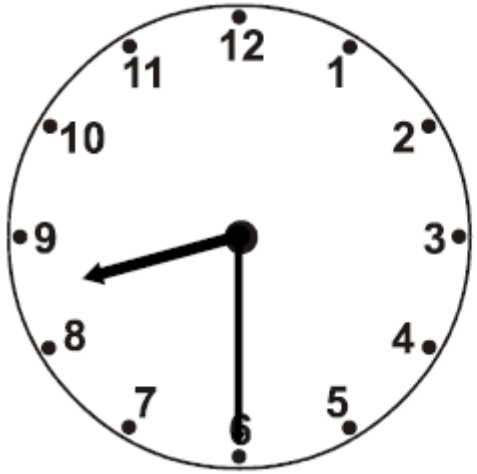

5.

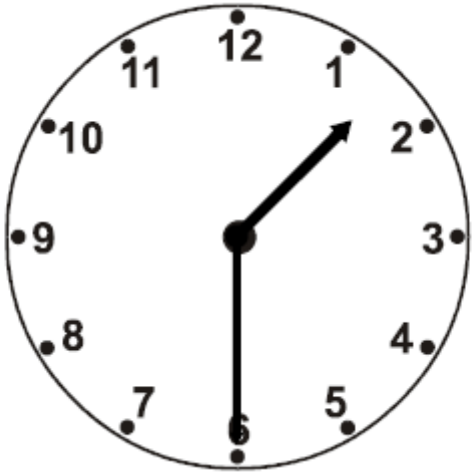

6.

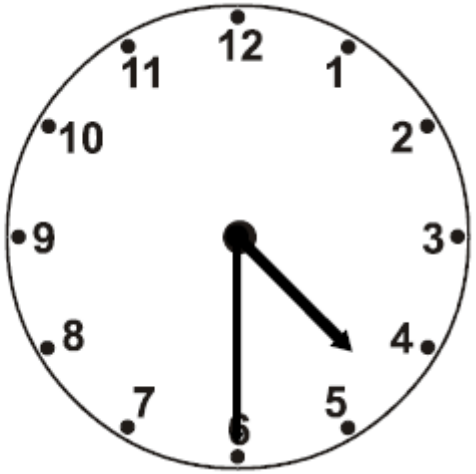

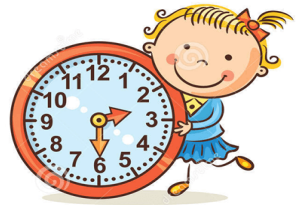

Ask someone at home to test you on reading o'clock and half past on a clock at home.

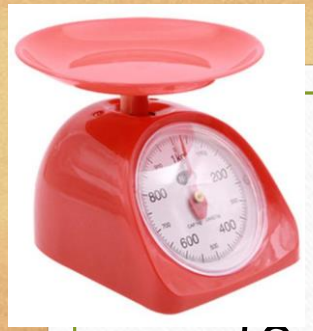

Year 2 Maths

Questions on the next slides....

13/05/20

LO: To measure mass using grams (g).

- Today you are going to do some practical maths involving measuring mass (how much something weighs).

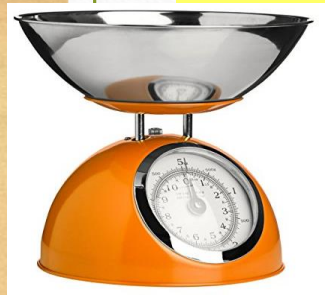

- For this you will need some weighing scales (hopefully you have some in the kitchen that use for cooking) and some objects to weigh e.g. pencil case, an apple, a cup etc.
- When you are measuring remember to:

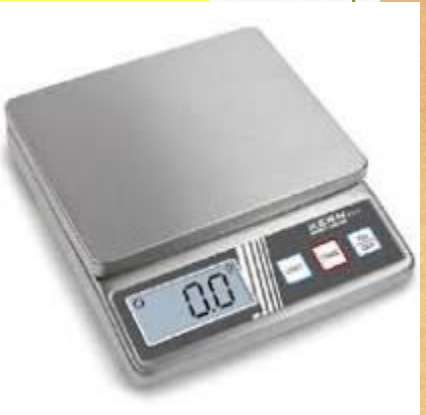

  - Set the scales to or look at the grams scale.
  - Let the weighing scales settle before recording the mass.

TASK 1

Year 2 Maths

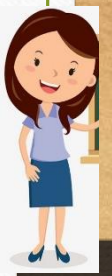

Draw the table carefully with a ruler.

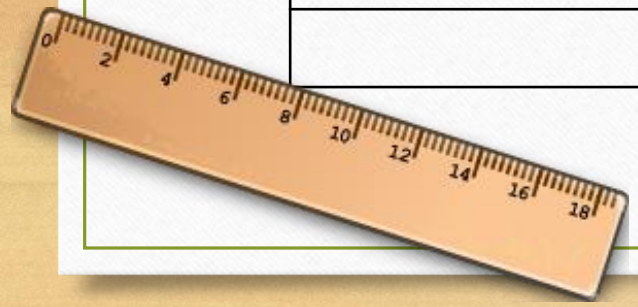

Draw this table into your book using a ruler.

Object	Estimate of mass (g)	Mass (g)

Now complete the task on the next slide.

TASK 1

Year 2 Maths

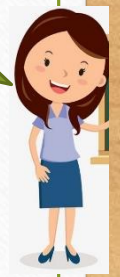

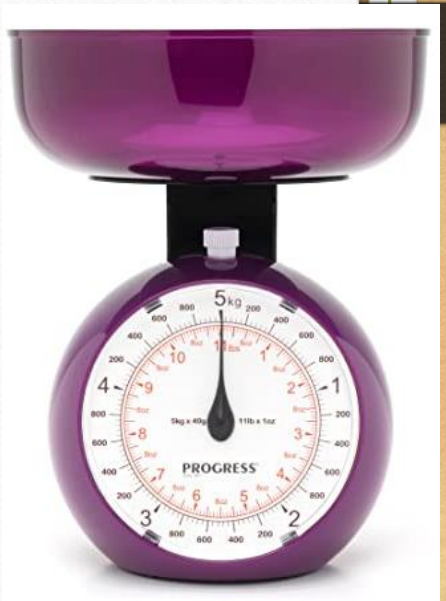

Be careful not to make a mess with the water!

Find six objects from around your house. These could be an apple, a cup, a phone etc.

1. Estimate (have an thoughtful guess) how much they will weigh. Write this down.
2. Place the object on the weighing scales.
3. Allow time for the scales to settle.
4. Using the scales (MAKE SURE IT'S GRAMS!) read the scale to the nearest 10g or if they are digital scales just write the number. Write this down.
5. Repeat for the other objects. Predict whether they will be heavier or lighter than the first object.

TASK 2

Year 2 Maths

Make sure you tidy up after you've completed the tasks!

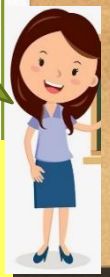

Now using your measurements do the following:

1. Put the containers in order from smallest mass to biggest mass.
2. Work out the difference between the biggest and smallest object.

   e.g. 120g - 70g = 50g
3. Add together the mass of the two lightest objects.
4. Write some number sentences using <, > and =

   e.g. the apple > a pen

Extension:

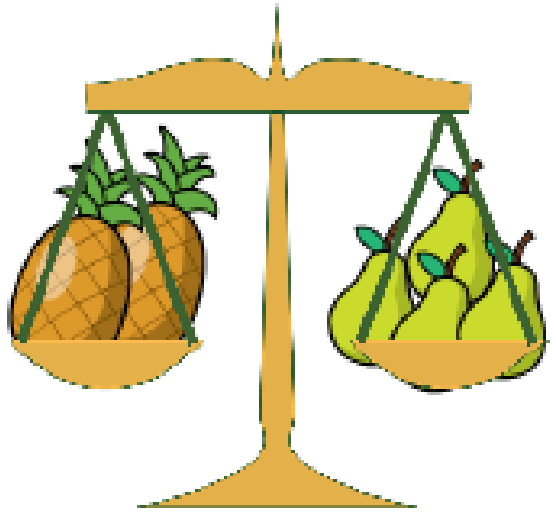

One pear weighs 10 cubes.
How many cubes will balance one pineapple?
Explain how you know.

Geography

Wednesday 13th May
LO: To locate the countries of the UK and Coventry.

- The country that we live in is called the United Kingdom (UK).
- The UK is made up of four different smaller countries: England, Scotland, Wales and Northern Ireland.

- TASK 1

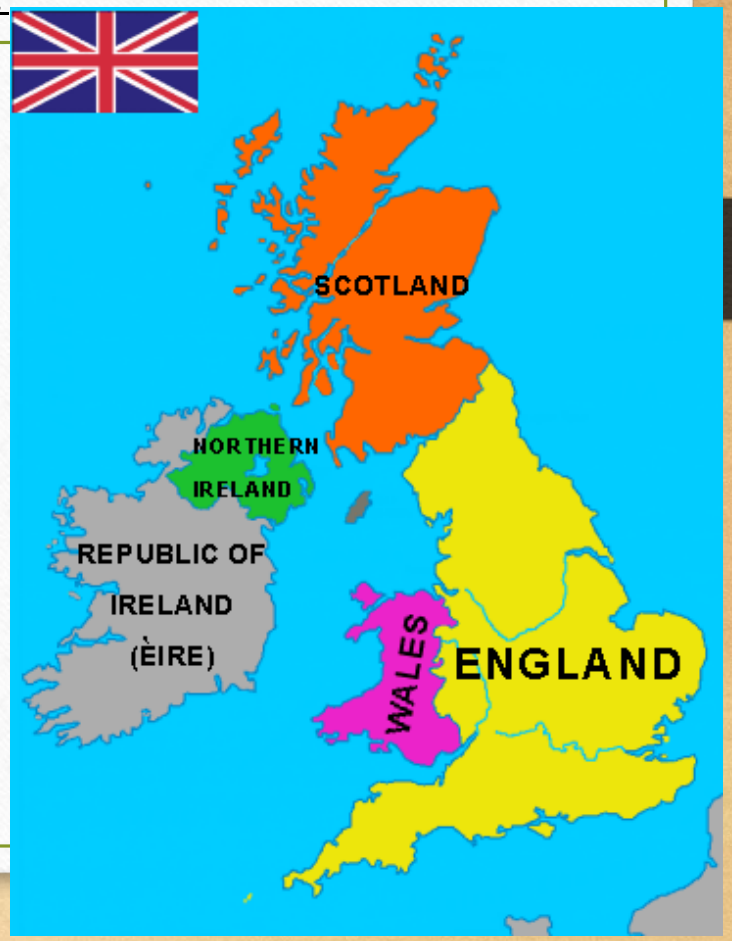

Look at the website below:
- https://www.bbc.co.uk/bitesize/articles/z42pnrd
- Watch the video and have a go at labelling the countries in Activity 1.

TASK 2 on next slide...

Geography

Wednesday 13th May

LO: To locate the countries of the UK and Coventry.

- TASK 2

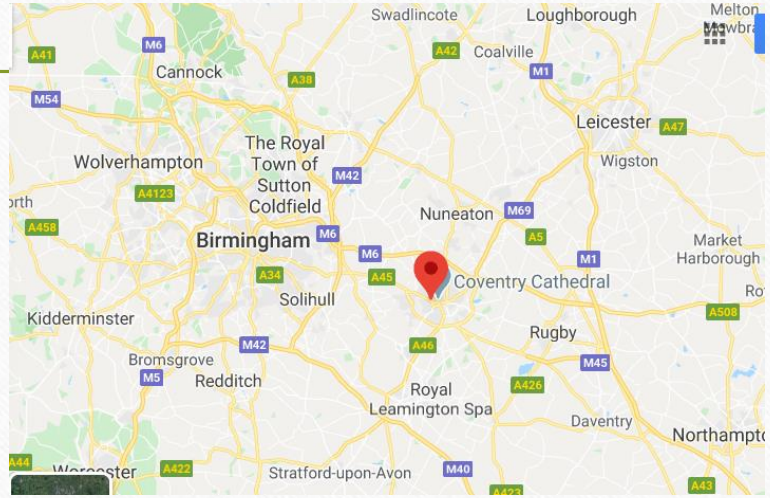

– Search for Coventry on Google Maps.
- Zoom out so that you can see where Coventry is within the UK.
  - What places are close by?
  - Where is Coventry within the British Isles?
  - Where is Coventry in relation to other places?

Year 1 – Talk to someone about where Coventry is in the UK.

Year 2 – Write a description of where Coventry is in the UK. Can you use compass directions? e.g. Coventry is east of Wales.

Year 3 – Write a detailed description of where Coventry is in the UK using compass directions comparing Coventry to other places e.g. Coventry is south of Leeds.

Bournebrook

Church of England Primary School

If you feel unsafe at home or are worried that a friend is not safe, call Mrs Patchett on 07787261064.

Remember to talk to someone on your Network Hand if you are worried about something.

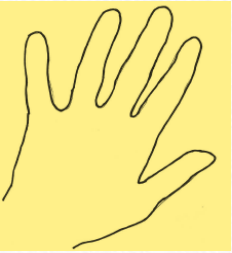

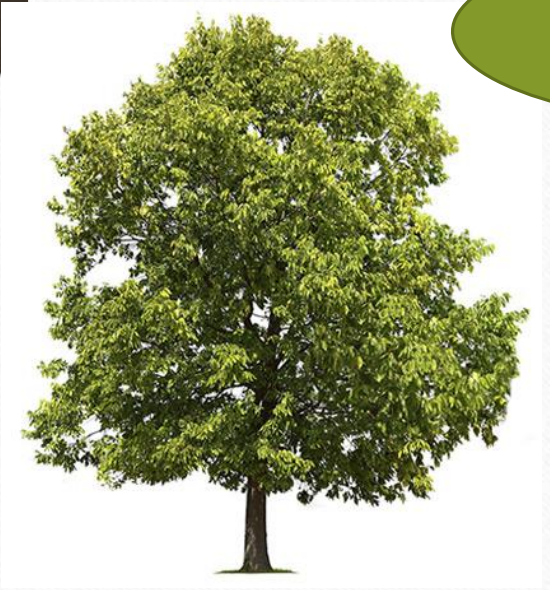

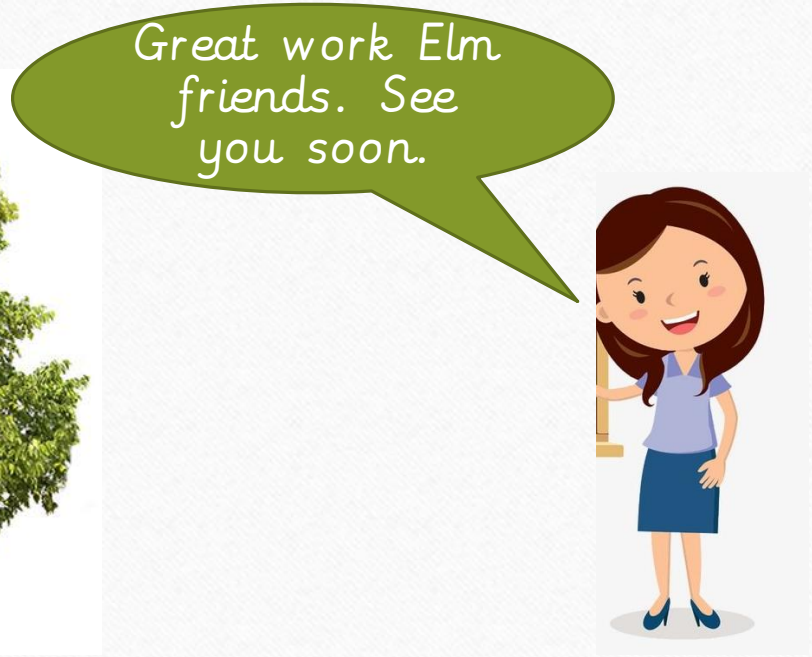

ChildLine 0800 1111

If nobody is listening to your worries or there is nobody to talk to, call Childline on 0800 1111

Adults at Childline are used to talking to children with worries and can help you.